Eidgenössische Technische Hochschule Zürich
Swiss Federal Institute of Technology Zurich

Computer Engineering and Networks Laboratory
Computer Engineering Group (TEC)

HS 2017 Prof. L. Thiele / X. He

# Discrete Event Systems

## Solution to Exercise Sheet 9

A classic complex system design involve many steps. Often enough, various components are designed independently, and then assemble together to shape the overall system. For example, a car manufacturer essentially assembles various parts produced by specialized suppliers. The combined behavior of the assembled parts results in the overall system behavior.

However, if some combined behavior are part of the specification (e.g., one can listen to the radio while driving), some others must be prevented (e.g., the engine must not start if the gas tank is open). The interaction between components must be controlled. That is the goal of *system specification*.

In this exercise, we look at two of the steps in this process. In the first exercise, we use representation of sets (and their translation into boolean expressions) in order to express a system property. Simple properties can be combined together to finally capture complex and high level ones, like the famous "*The system is safe*"... what ever that means, depending on the context. But, almost always, there is more than one option to satisfy all specifications. Otherwise, we would all have the same car, phone... In the second exercise, we use Binary Decision Diagrams to compare two boolean equations. In our context, this can be useful to guarantee that our system design (the choices we made) satisfies indeed the system's specifications, formulated as a boolean equation.

# 1 Sets Representation

## 1.1 Warm-up

In the early the design phase of a system, it is common to qualify some of the accessible states as *faulty*, or *error* states. One goal is to ensure that the system won't enter such states. Let us define a few sets of states:

- $X$: the whole set of states,
- $N$: the set of nominal states,
- $E$: the set of error states,
- $O$: the set of state where there is a memory overflow.

We denote by $\psi_Q$ the characteristic function of the set $Q$, i.e., $x \in Q \Leftrightarrow \psi_Q(\sigma(x)) = 1$ where $\sigma(x)$ is the binary encoding of the state $x$.

For each sub-question bellow, first draw a 2D-representation of the sets of states before answering.

**a)** What is $\psi_X$, the characteristic function of the whole set of states?

**b)** "*Each state is either a nominal or an error state*". Express this property in term of sets and characteristic functions.

**c)** "*If a state is in the overflow set, it is not a nominal state*". Express this property in term of sets and characteristic functions.

**d)** Describe $Q_1$, the set of error states which are not an overflow, in term of sets and characteristic functions.

**e)** Describe $Q_2$, satisfying "$O \Rightarrow E$", i.e., the set of state for which this property holds, in term of sets and characteristic functions.
*Hint:* "$O \Rightarrow E$" reads "$O$ implies $E$", in other words, if a state is in $O$, then it is in $E$. Beware that we look for the states for which this property holds true, not a relation between $O$ and $E$.

**a)**

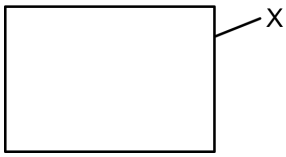

$\psi_X = 1$

**b)**

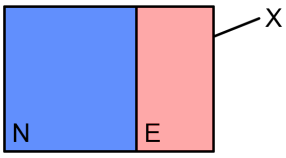

$N \cup E = X \quad \Leftrightarrow \quad \psi_N + \psi_E = 1$

**c)**

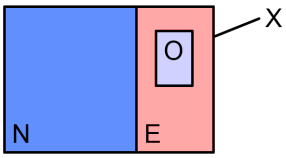

$N \cap O = \emptyset \quad \Leftrightarrow \quad \psi_N \cdot \psi_O = 0$

**d)**

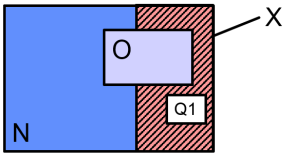

$Q_1 = E \backslash O \quad \Leftrightarrow \quad \psi_{Q_1} = \psi_E \cdot \overline{\psi_O}$

**e)**

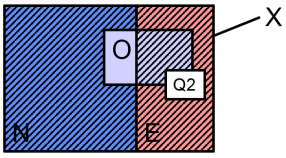

$Q_2 = (O \cap E) \cup \overline{O} \quad = (O \cup \overline{O}) \cap (E \cup \overline{O}) \quad \Leftrightarrow \quad \psi_{Q_2} = \psi_E + \overline{\psi_O}$
$= X \cap (E \cup \overline{O})$
$= E \cup \overline{O}$

## 1.2 Specification composition

Bellow are a set of constraints, expressed in a textual form, and a set of boolean variables that encode the system states. Your task consists in **(i) expressing each of the constraints** independently, **(ii) combining them** to express the overall system specification.

The system we consider is a sensor network composed of 3 sensor nodes, a bus and a sink (a node where data is collected). The network can be on nominal or bootstrapping mode. In order to save energy, nodes are put in sleep mode whenever possible.

**C1** When one node in using the bus, the sink must be awake to receive data.

**C2** No more than one node can use the bus at the same time.

**C3** In bootstrapping mode, the sink must be awake and the nodes cannot use the bus.

We consider the following encoding:

| | |
|---|---|
| $x_s = 1$ | The sink is awake. |
| $x_b = 1$ | The network is in bootstapping mode. |
| $x_i = 1$ | Node $i$ is using the bus ($i \in \{1, 2, 3\}$). |

**a)** Express the specification of **C1**, **C2** and **C3**.

**b)** What is the specification of the desired behavior? **Hint:** All constraints should be satisfied.

C1 $\psi_{C1} = (x_1 + x_2 + x_3)x_s$

C2 $\psi_{C2} = x_1\overline{x_2}\overline{x_3} + \overline{x_1}x_2\overline{x_3} + \overline{x_1}\overline{x_2}x_3 + \overline{x_1}\overline{x_2}\overline{x_3}$

C3 $\psi_{C3} = x_b x_s \overline{x_1}\overline{x_2}\overline{x_3}$

The specification consists in satisfying all constraints at all times:

$$\psi_N = \psi_{C1} \cdot \psi_{C2} \cdot \psi_{C3}$$

# 2 Binary Decision Diagrams

For an Ordered Binary Decision Diagram (OBDD), we denote by $\Pi : x_1 < x_2 < \ldots < x_n$ the variable order, where $x_1$ is the highest variable of the tree, $x_2$ the second highest, and so on. An ordering $\Pi_1$ is said to be better than $\Pi_2$ for an OBDD $G$ if $G$ contains less nodes when using $\Pi_1$ rather than $\Pi_2$ (eventually after merging equivalent nodes).
In the following, use the following notation to represent BDDs: A solid arc (———) if the variable labeling the parent node evaluates to 1, and the dashed arc (− − − −) otherwise. **Do not** use color (it is a bad habit to take...).

## 2.1 Verification using BDDs

You are in the process of designing a processing architecture. Your specification analysis results in the following desired function to implement:

$$f_1 : (x_1\overline{x_2} + x_1x_3 + \overline{x_2}x_3 + \overline{x_1}x_2\overline{x_3})$$

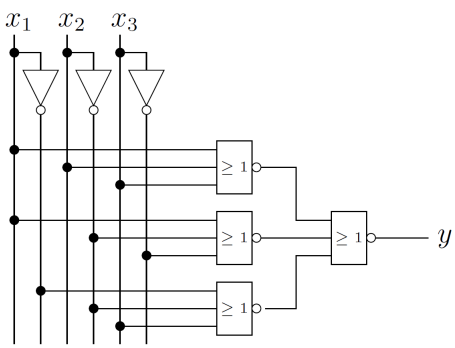

For practical reason, you only dispose of invert- and NOR- gates to implement your circuit. Considering those constraints, your automated synthesis program returns this schematics:

Your team-leader is quite old fashion and does trust these new fancy software so much (or maybe he/she is just testing you!). He/She asks that you verify the schematic circuit does indeed implement the same function as $f_1$. This can be done efficiently using BDDs.

**a)** Express the function $f_2$ realized by the circuit.

**b)** Draw and compare the minimized ODBBs of $f_1$ and $f_2$ using the ordering of variables $\Pi: \ x_1 < x_2 < x_3$. Do they implement the same behavior?

**a)** $f_2 : y = \overline{\overline{x_1 + x_2 + x_3} + \overline{x_1 + \overline{x_2} + \overline{x_3}} + \overline{\overline{x_1} + \overline{x_2} + x_3}}$

**b)** For $f_1$, we have

*Fall* $x_1 = 0$

$y_{|x_1=0} = \overline{x_2}x_3 + x_2\overline{x_3}$

*Fall* $x_2 = 0$

$y_{|x_1=0,x_2=0} = x_3$

*Fall* $x_2 = 1$

$y_{|x_1=0,x_2=1} = \overline{x_3}$

*Fall* $x_1 = 1$

$y_{|x_1=1} = \overline{x_2} + x_3 + \overline{x_2}x_3$

*Fall* $x_2 = 0$

$y_{|x_1=1,x_2=0} = 1$

*Fall* $x_2 = 1$

$y_{|x_1=1,x_2=1} = x_3$

For $f_2$, we have

*Fall* $x_1 = 0$

$y_{|x_1=0} = \overline{\overline{x_2 + x_3} + \overline{\overline{x_2} + \overline{x_3}}}$

*Fall* $x_2 = 0$

$y_{|x_1=0,x_2=0} = \overline{\overline{x_3} + \overline{1 + \overline{x_3}}} = x_3$

*Fall* $x_2 = 1$

$y_{|x_1=0,x_2=1} = \overline{\overline{1} + \overline{\overline{x_3}}} = \overline{x_3}$

*Fall* $x_1 = 1$

$y_{|x_1=1} = \overline{\overline{1} + \overline{1} + \overline{\overline{x_2} + x_3}} = \overline{x_2} + x_3$

*Fall* $x_2 = 0$

$y_{|x_1=1,x_2=0} = 1$

*Fall* $x_2 = 1$

$y_{|x_1=1,x_2=1} = x_3$

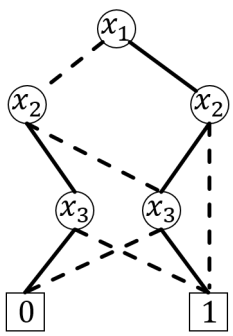

Both BDDs have the same falls. They are equivalent.

## 2.2 BDDs with respect to different orderings

**a)** Consider the boolean function $g(x_1, x_2, y_1, y_2) = (x_1 == y_1) \cdot (x_2 == y_2)$ and the ordering of variables $\Pi : x_1 < x_2 < y_1 < y_2$. Give the Boole-Shannon decomposition of $g$ with respect to $\Pi$.
*Hint:* "$(x == y)$" is a short for the boolean expression: $x \cdot y + \overline{x} \cdot \overline{y}$

**b)** Draw the corresponding OBDD for $g$.

**c)** Let us now consider the new ordering $\Pi' : x_1 < y_1 < x_2 < y_2$. Use it to reconstruct the OBDD of $g$. Is $\Pi'$ a better ordering than $\Pi$ for $g$?

**a)** $g = x_1\{x_2[y_1(y_2) + \overline{y_1}(0)] + \overline{x_2}[y_1(\overline{y_2}) + \overline{y_1}(0)]\} + \overline{x_1}\{x_2[y_1(0) + \overline{y_1}(y_2)] + \overline{x_2}[y_1(0) + \overline{y_1}(\overline{y_2})\}$

**b)**

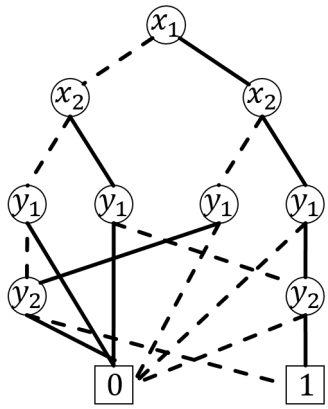


**c)**

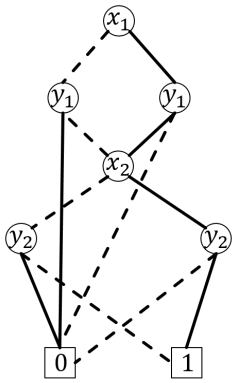

With the new ordering $\Pi'$, the Boole-Shannon decomposition becomes

$$g = x_1\{y_1[x_2(y_2) + \overline{x_2}(\overline{y_2})] + \overline{y_1}[0]\} + \overline{x_1}\{y_1[0] + \overline{y_1}[x_2(y_2) + \overline{x_2}(\overline{y_2})]\}$$

This is a better ordering as it leads to a OBDD with fewer nodes as with $\Pi$ (6 instead of 9).